Can I name 2D shapes?

2D shapes are shapes which are flat. Have a look at the difference between 2D and 3D shapes.

3D shapes

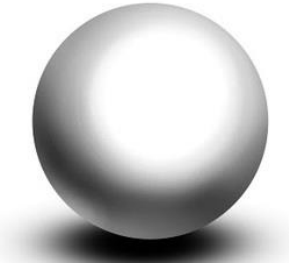

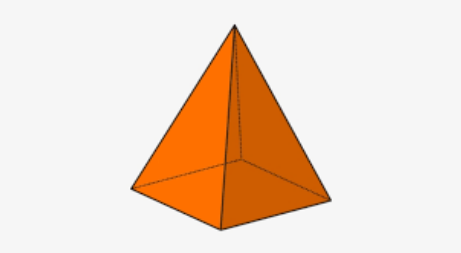

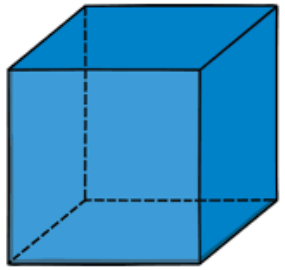

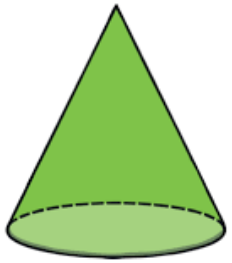

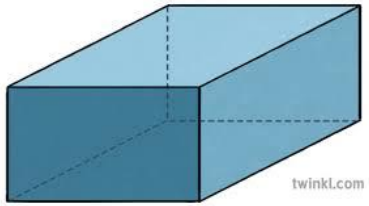

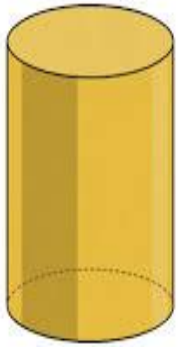

2D shapes

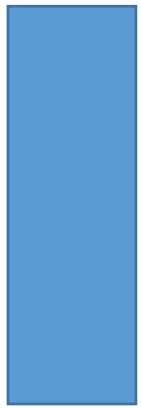

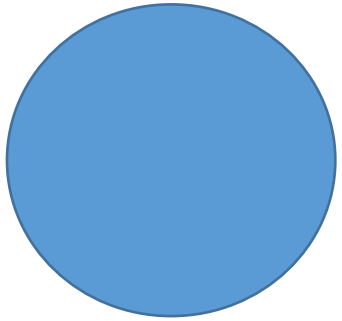

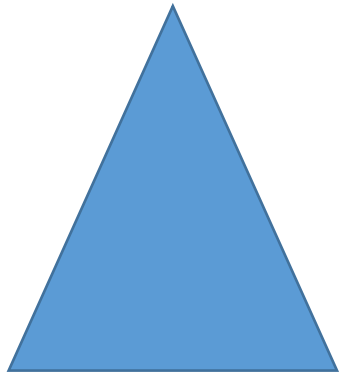

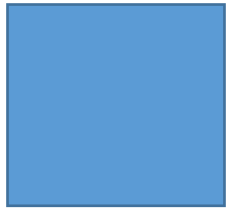

Look at these shapes. For each shape, talk about the corners and edges/sides.

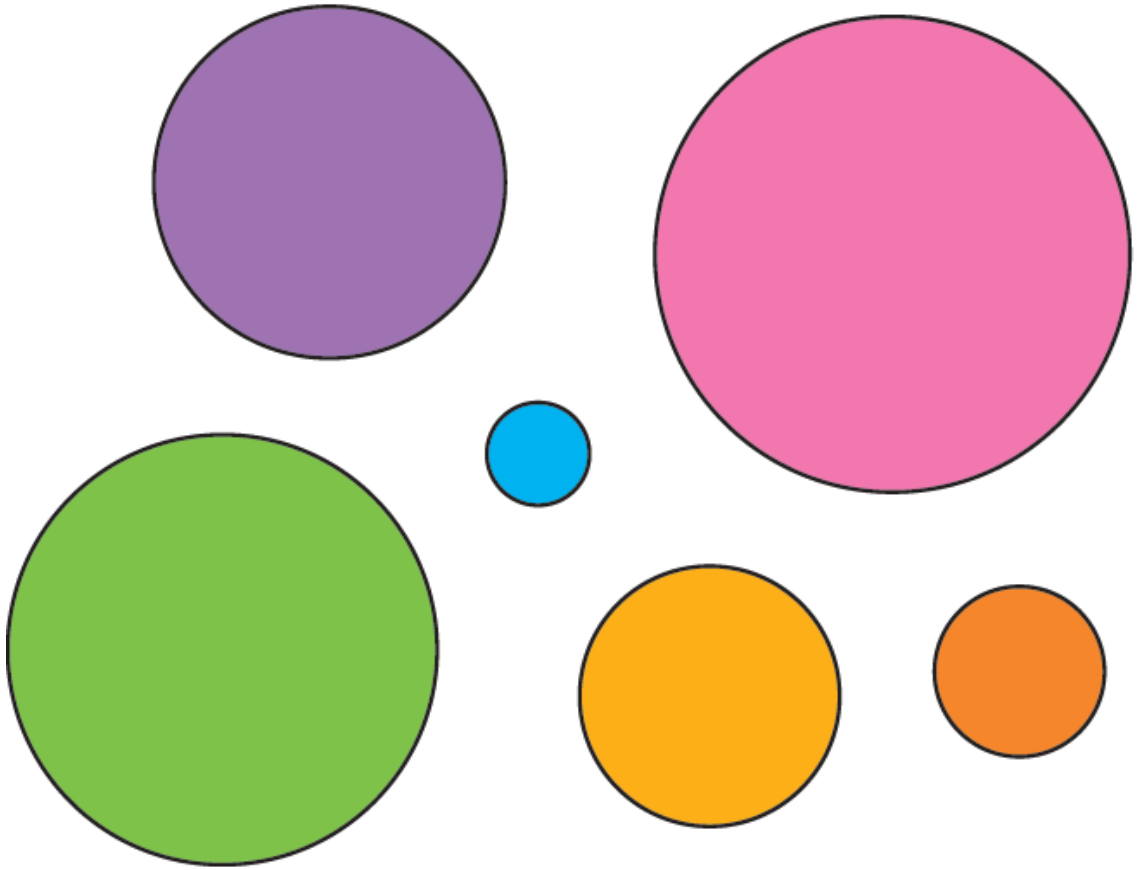

Circle

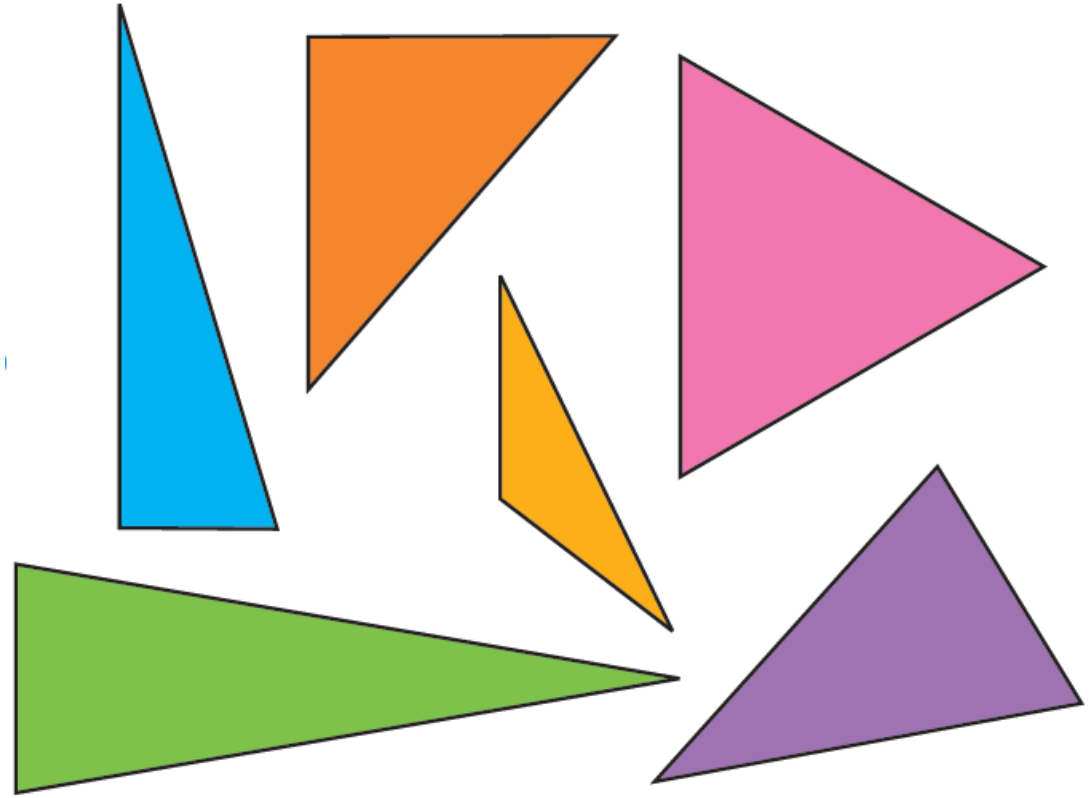

Triangle

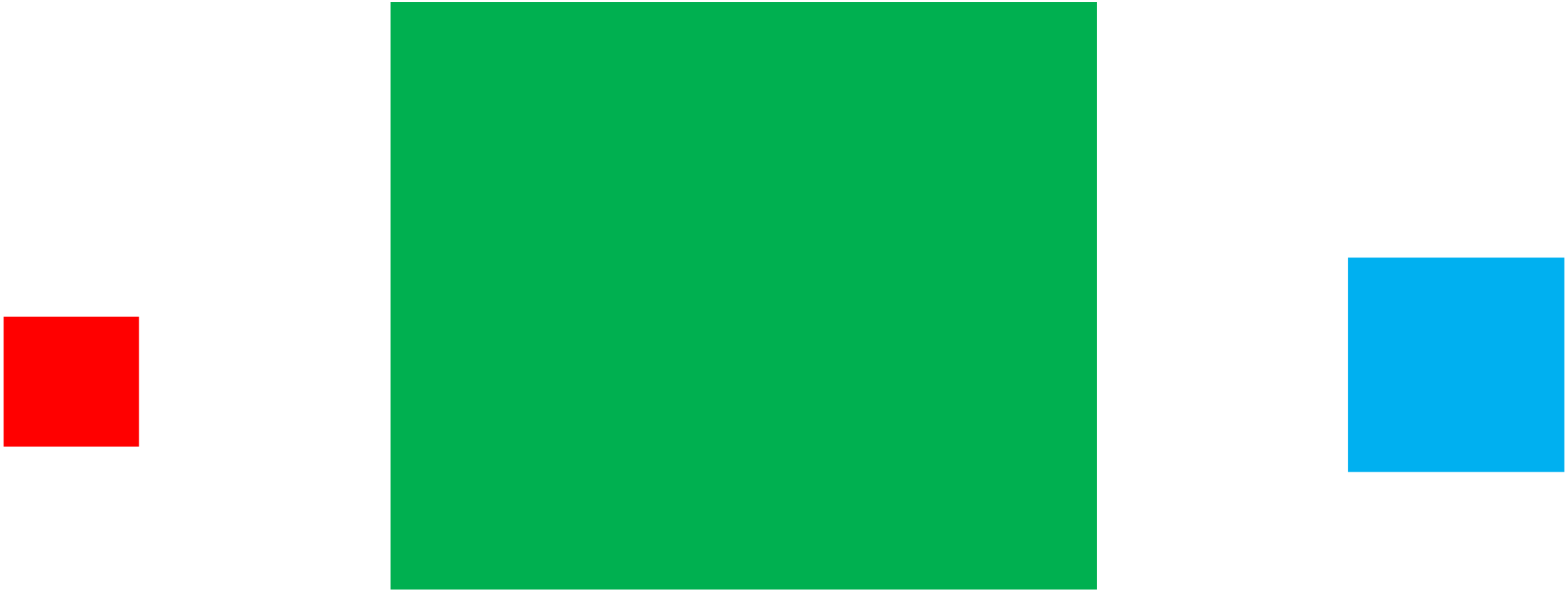

Square

Rectangle

Now have a look around your house for objects which are circles, squares, rectangles and triangles!

Use the words to help you name the shapes.

square	rectangle	circle	triangle

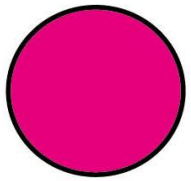

_____

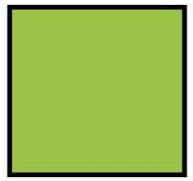

_____

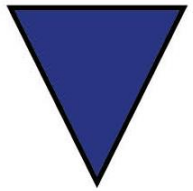

_____

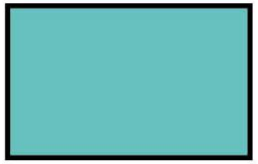

_____

Circle the rectangles and tick the triangles.

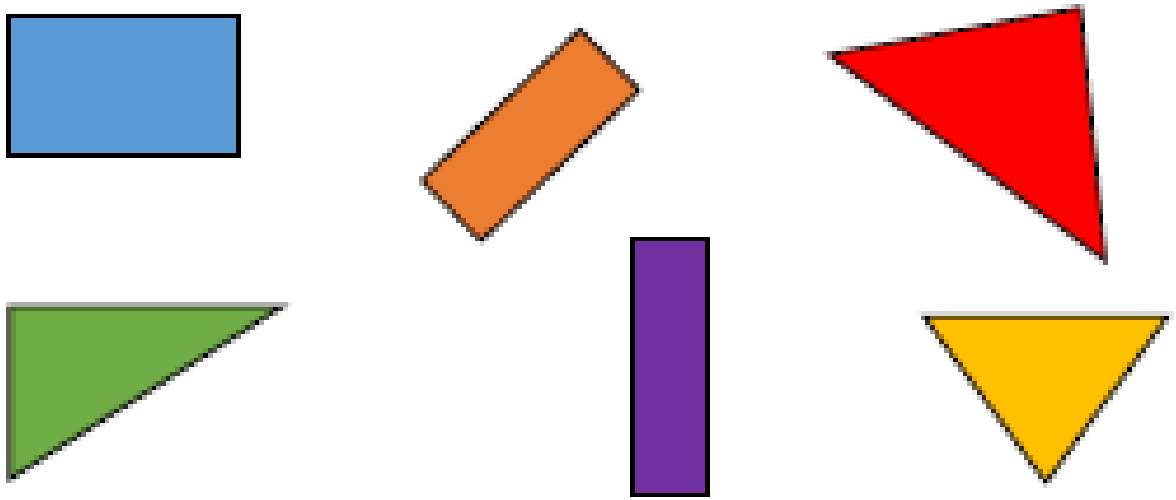

Circle the squares and tick the circles.

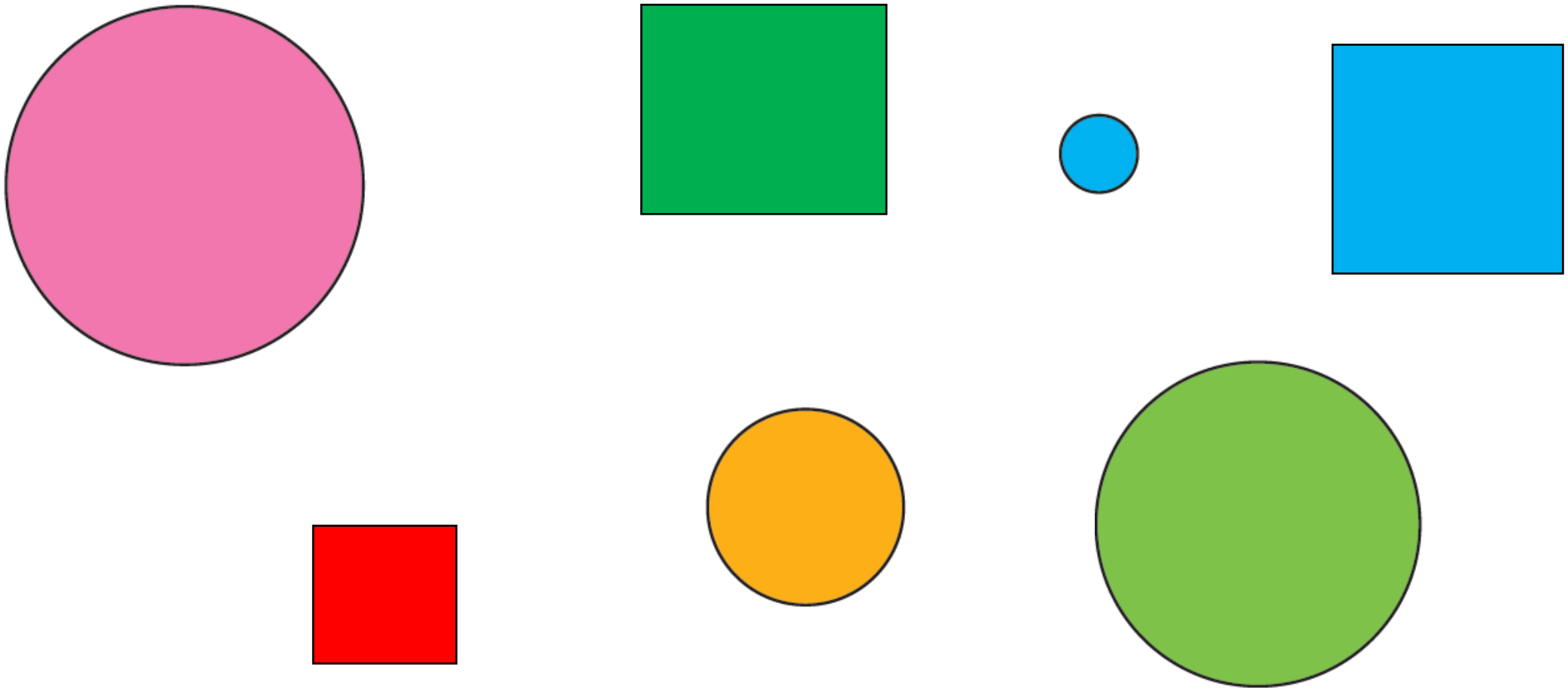

Part of this shape is hidden. What could it be? How do you know? Explain your thinking.

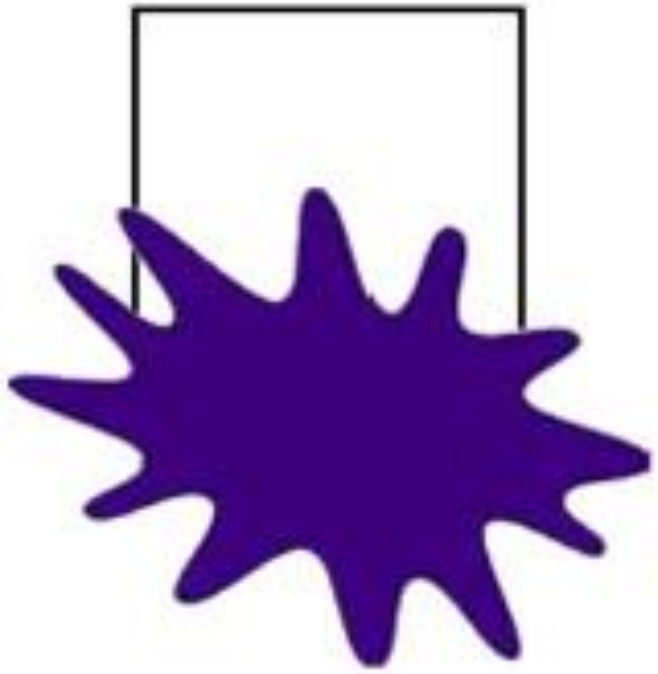