22.01.21

# Can I compare amounts?

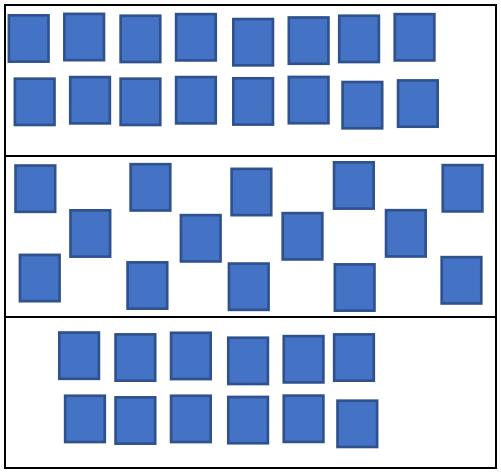

Use the words 'greater than', 'less than' and 'equal to' to complete the sentences.

is _____

is _____

is _____

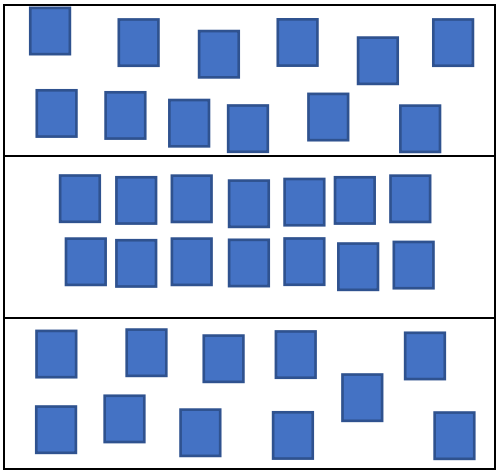

Use the words 'greater than', 'less than' and 'equal to' to complete the sentences.

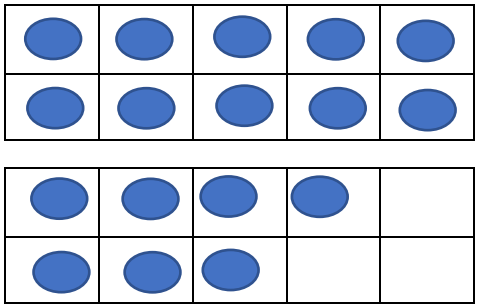

is _____

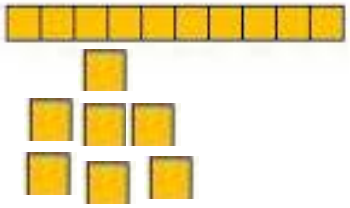

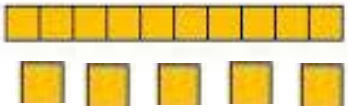

is _____

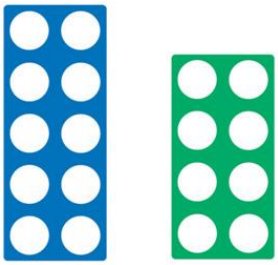

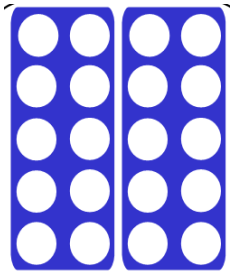

is _____

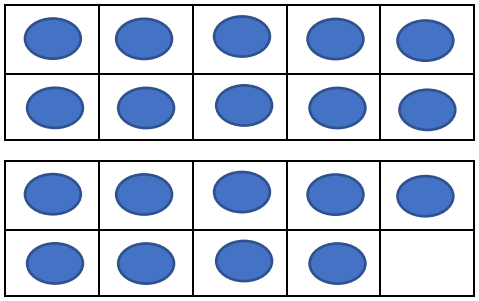

Draw your own counters to make the sentences true.

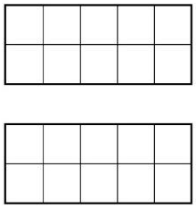

is less than

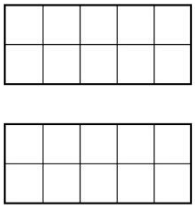

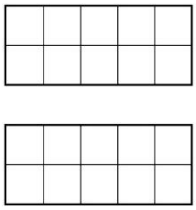

is greater than

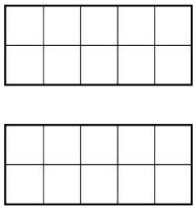

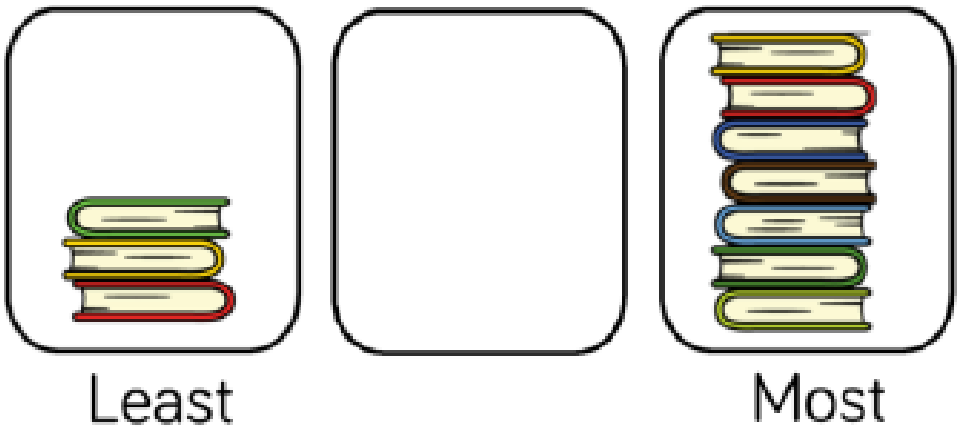

Look at how many books there are in the least and most boxes.

How many books can go in the middle box? Write all the answers there could be in the box!

Which is greater? A or B? Explain how you know.

A 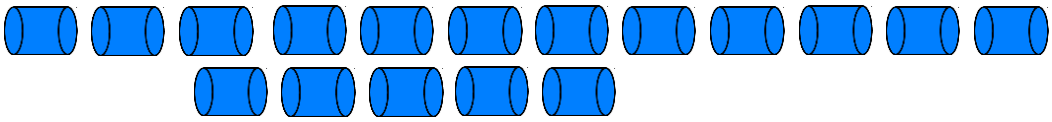

B 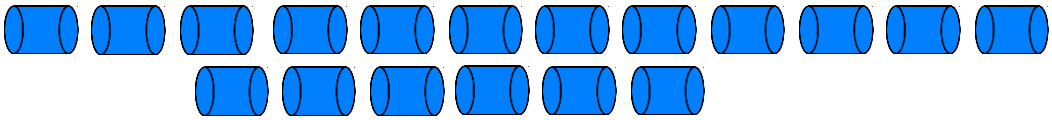

_____

_____

_____