Divide by 8

1 Complete the sentences.

a)

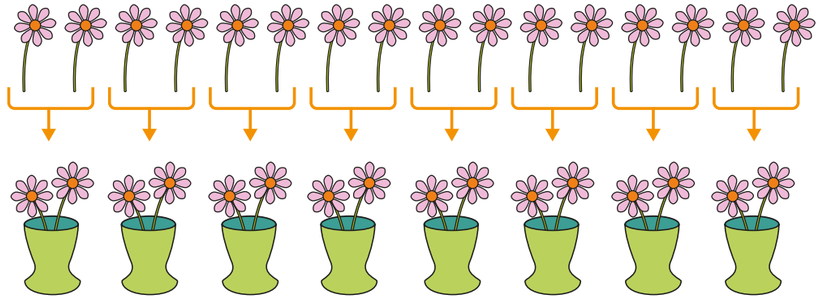

There are 16 flowers.

There are 8 vases.

Each vase has 2 flowers.

16 shared into 8 equal groups is 2

b)

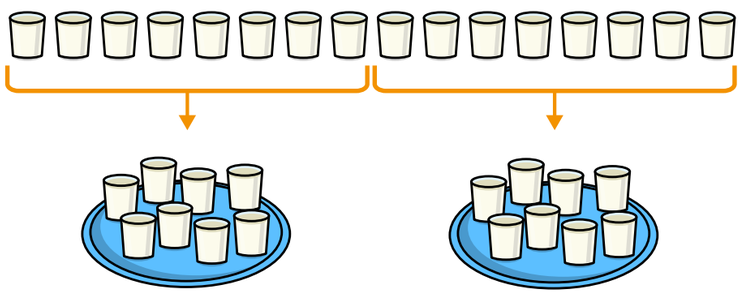

There are 16 glasses of milk.

There are 8 glasses of milk on each tray.

There are 2 trays.

16 shared into 2 equal groups is 8

2 Use the arrays to help you complete the divisions.

Draw on the arrays to show your workings.

a)

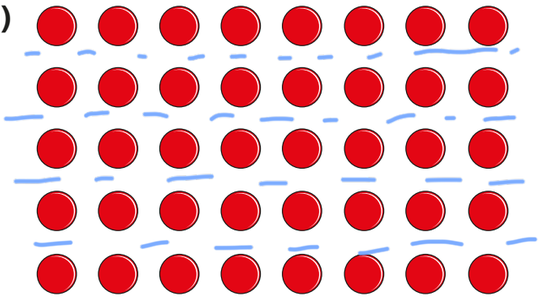

40 ÷ 8 = 5

b)

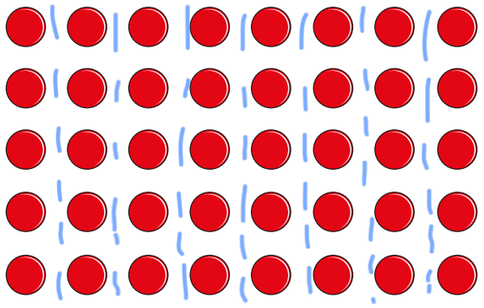

40 ÷ 5 = 8

3

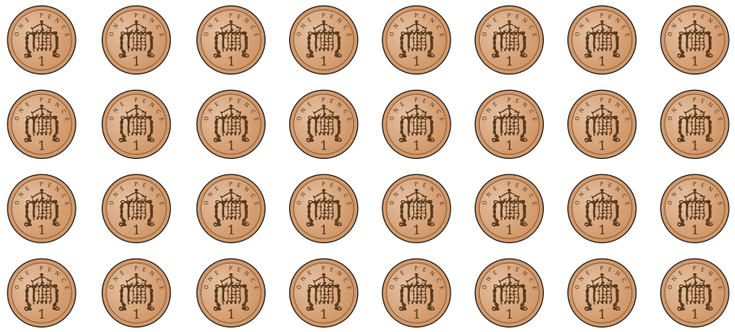

32 coins are shared between 8 people.

How many coins does each person get?

Complete the division.

32p ÷ 8 = 4p

© White Rose Maths 2019

4 Complete the bar models and division statements.

a)

24	
12	12

24 ÷ 2 = 12

b)

24			
6	6	6	6

24 ÷ 4 = 6

c)

24							
3	3	3	3	3	3	3	3

24 ÷ 8 = 3

What do you notice?

5 40 kg of potatoes are packed into 8 kg bags.

How many 8 kg bags can be filled?

5

6

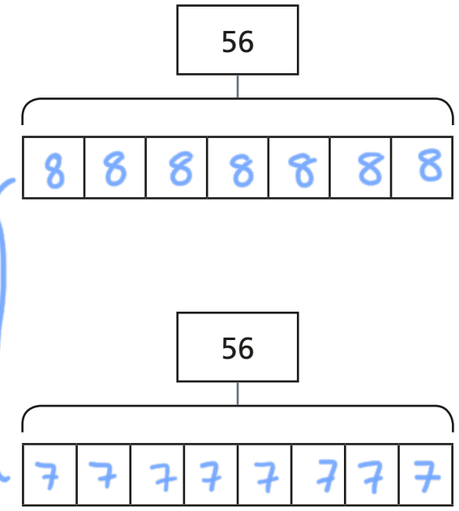

a) Match the number story to the bar model.

56 sweets are shared equally between 8 party bags.

56 sweets are put into party bags. There are 8 sweets in each bag.

b) Complete the bar models.

c)

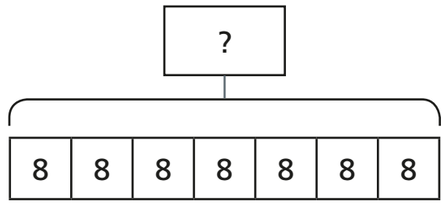

Think of a number story to match this bar model.

7 Circle the numbers that divide by 8 exactly.

23 28 32 64 65

How did you work this out?

© White Rose Maths 2019